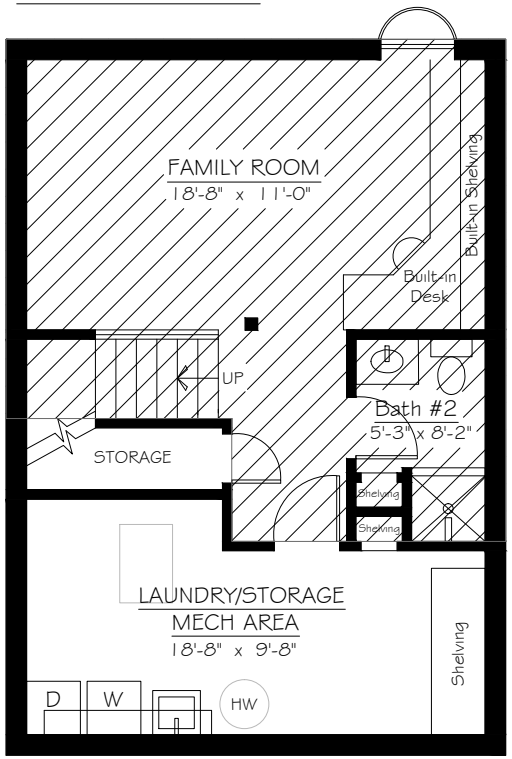

Finished Square Feet = 370

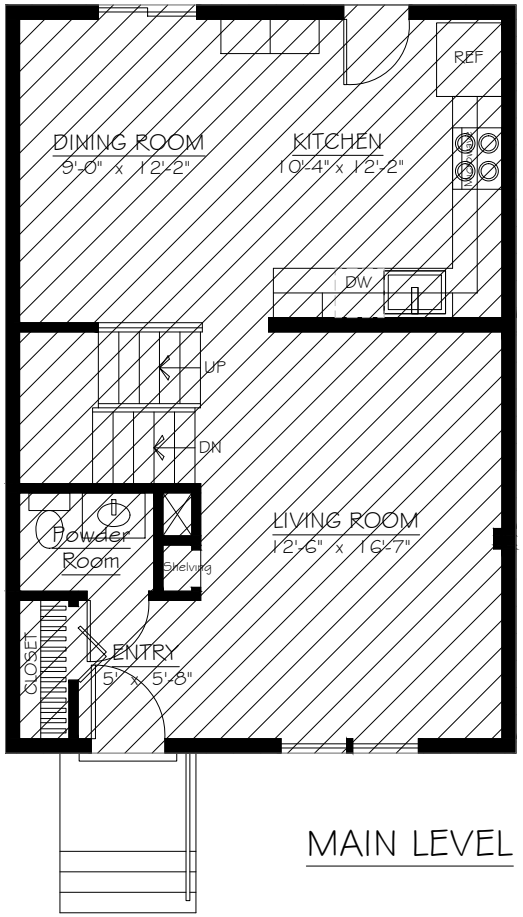

LOWER LEVEL

Finished Square Feet = 633

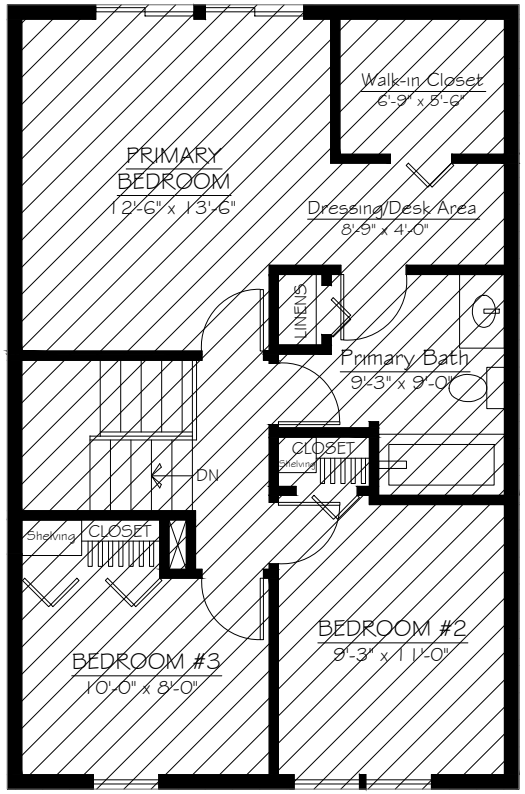

MAIN LEVEL

Finished Square Feet = 665

UPPER LEVEL